KS1 Science Investigation LA

Equipment - (Circle what you used)

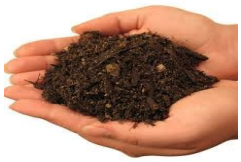	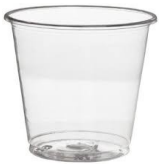	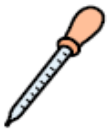 pipette	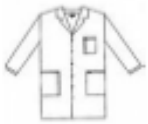
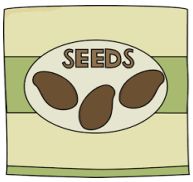	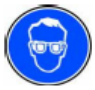 safety goggles	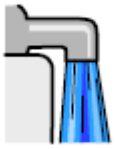	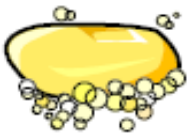
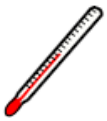 thermometer	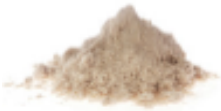	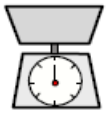 scales	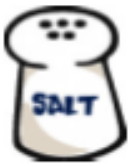

Method (what you did)

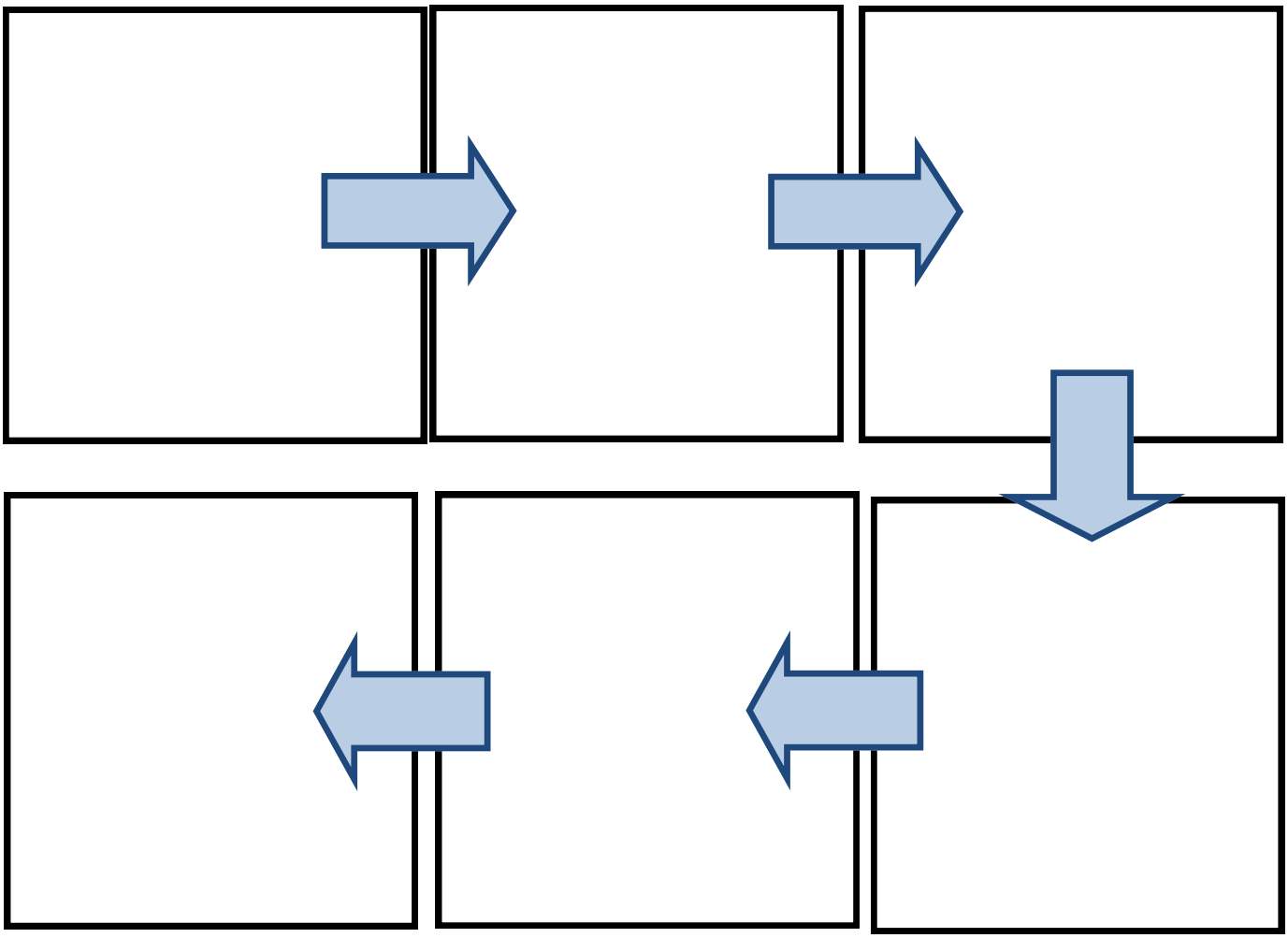

KS1 Science Investigation LA

Prediction

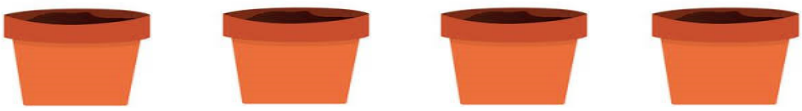

Results

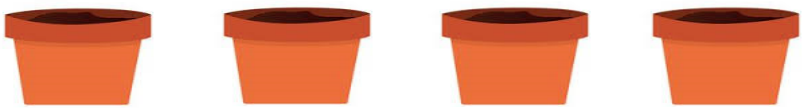

KS1 Science Investigation MA

What are we investigating? Why?

Equipment (Draw and Label)

Method (what are we going to do) Annotated

Prediction

KS1 Science Investigation HA

Results

	Plant Height after 2 days	Plant height after 3 days	Plant height after 4 days
Window Sill			
Cupboard			

Graph

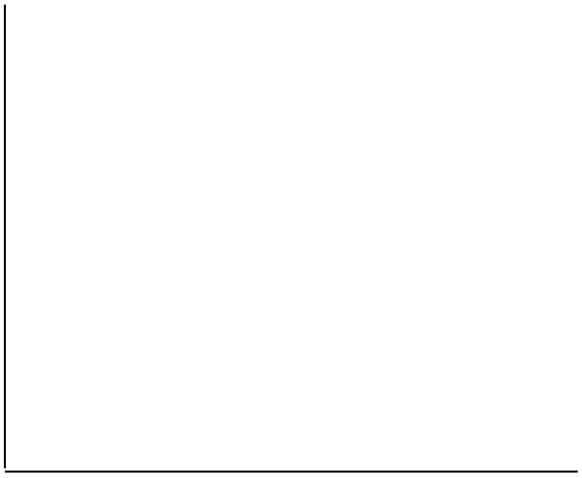

Observations

The flower that grew the most was_____.

It was _____ cm tall.

The flower that grew the least was_____

It was _____cm tall.

Conclusion (What does this tell you?)

KS1 Science Investigation HA

What are we investigating? Why?

Equipment (Draw and Label)

Method (what are we going to do)

_____

_____

_____

_____

_____

_____

Prediction

_____

_____

KS1 Science Investigation HA

Results

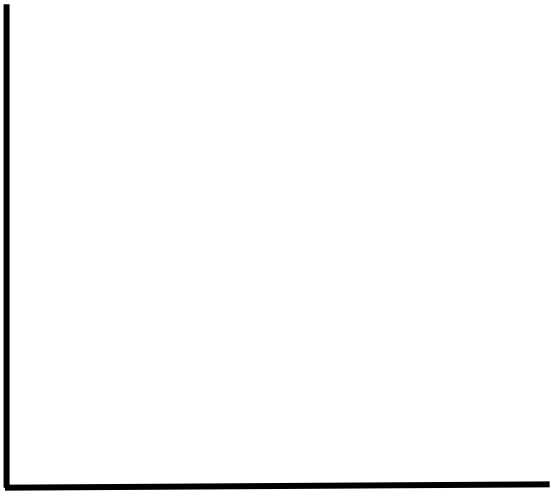

Observations

_____

_____

_____

_____

Conclusion (What does this tell you?)